Geometry – Circles and their Properties **Name** _____

15a Homework: A Line Tangent to a Circle **Pd** _____ **Date** _____

Determine if $\overline{AB}$ is tangent to the circle.

1.

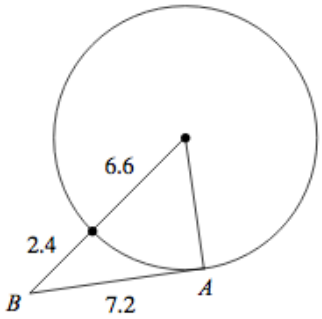

2.

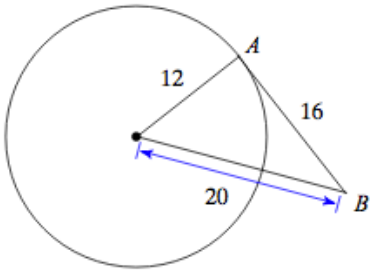

3.

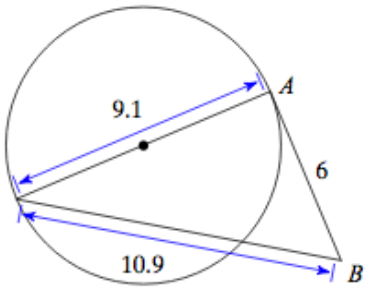

Find the measure of the indicated angle. Lines which appear to be tangent are tangent.

4.

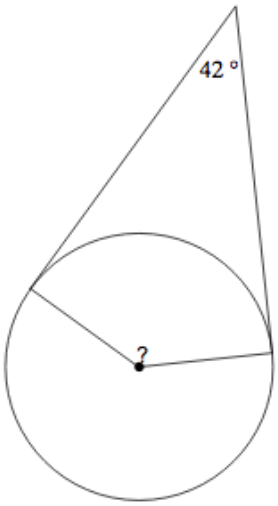

5.

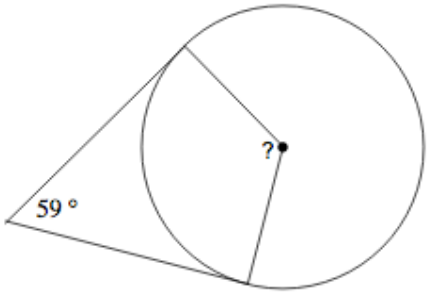

6.

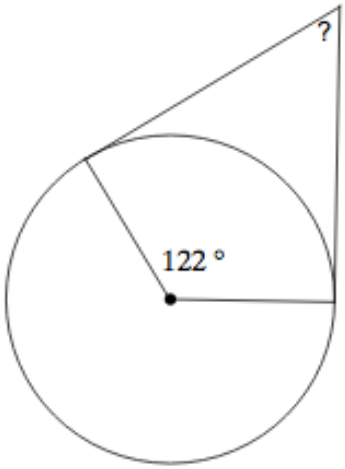

7.

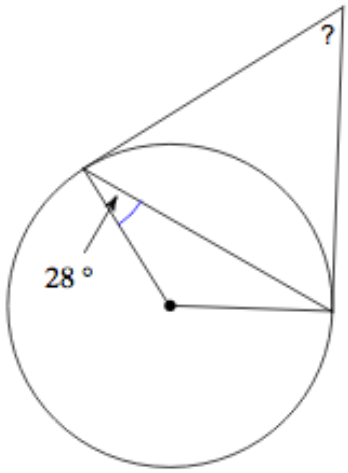